Nom: _____

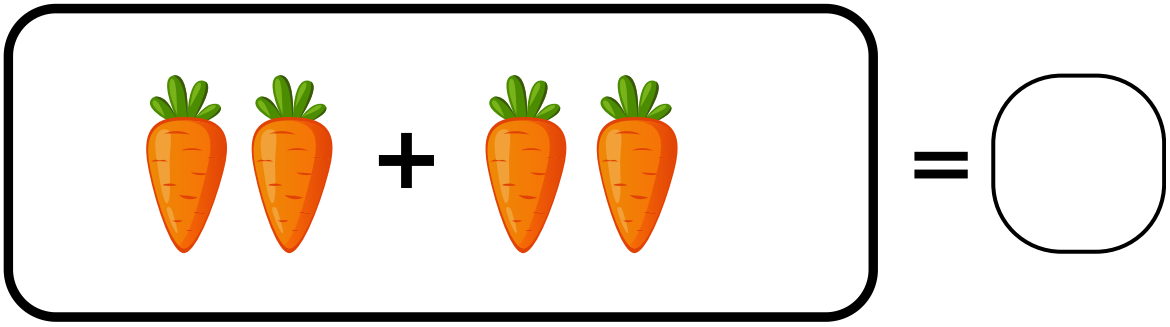

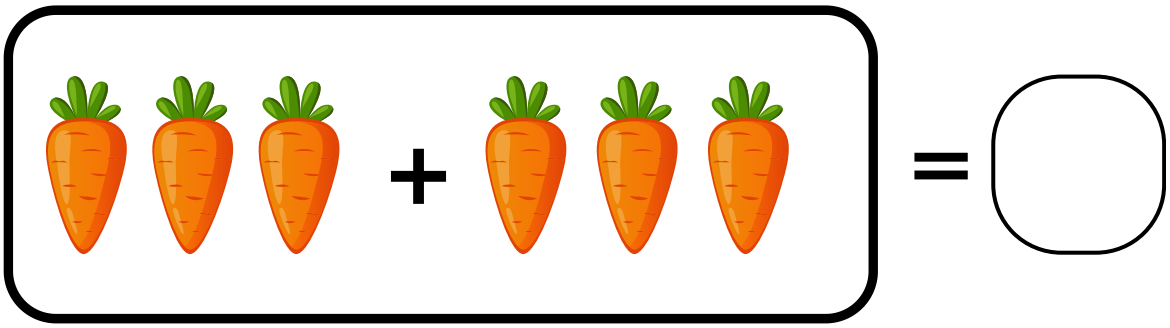

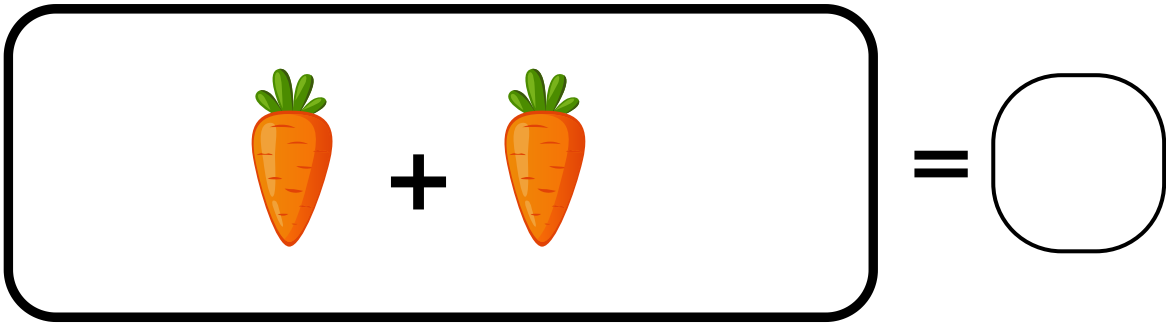

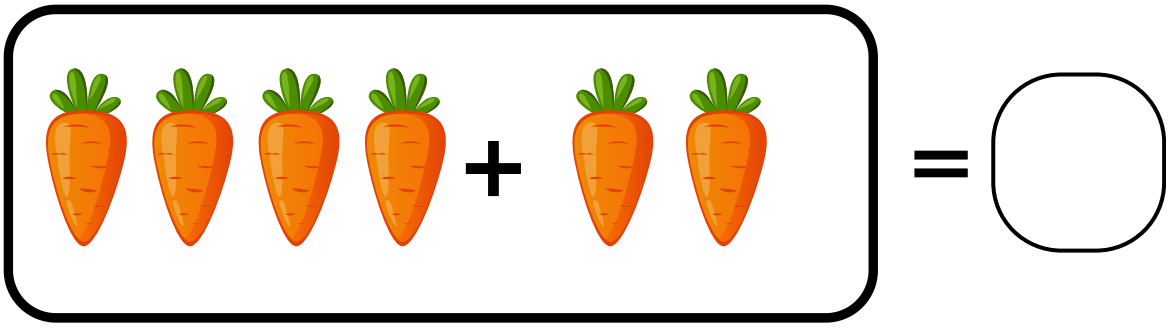

Écris la réponse dans la case.