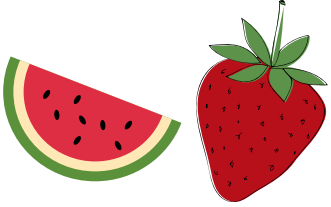

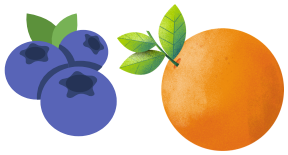

JE COMPTE LES FRUITS.

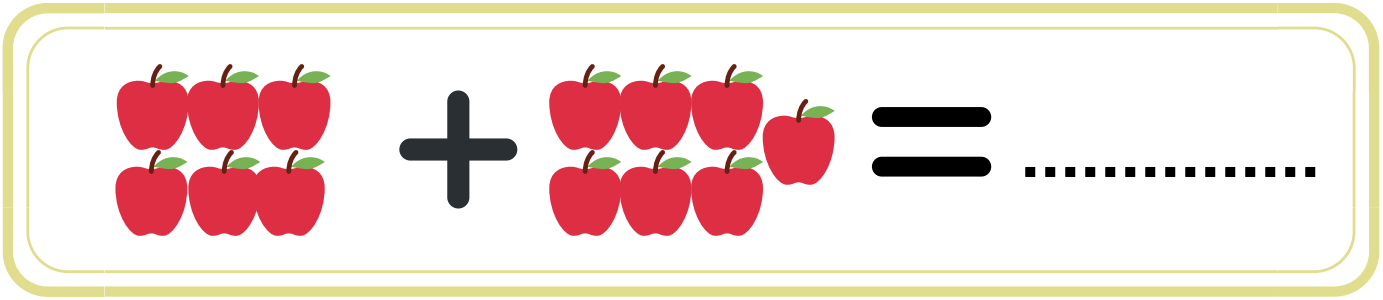

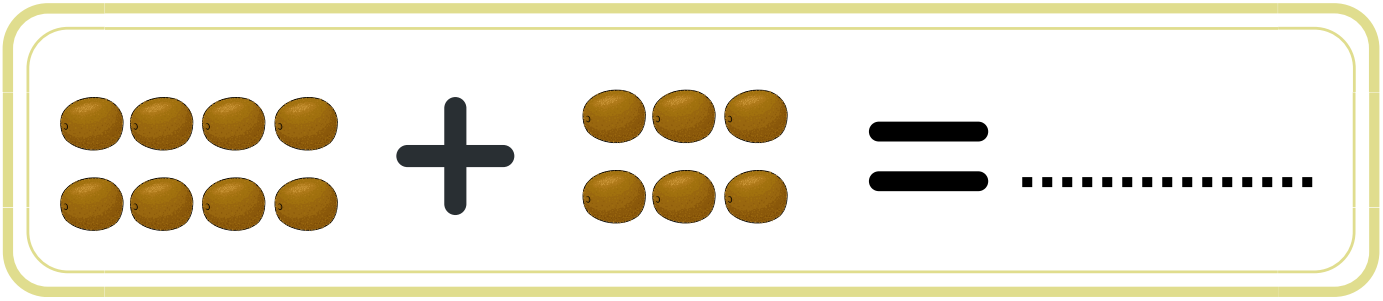

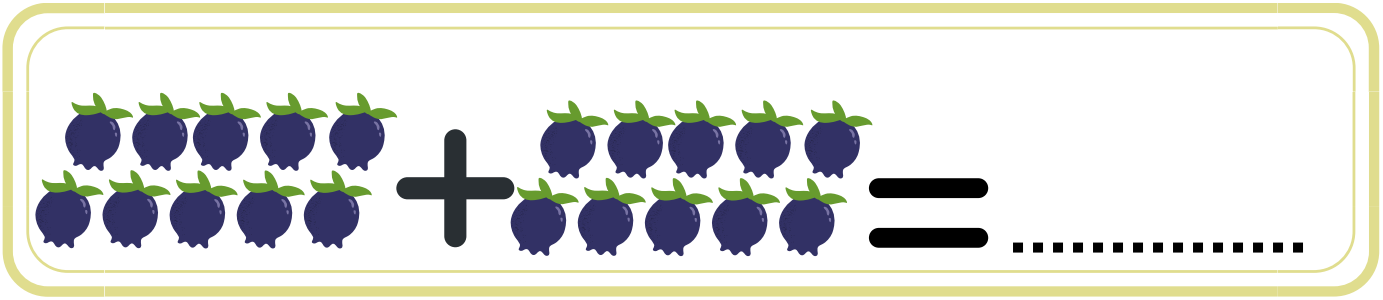

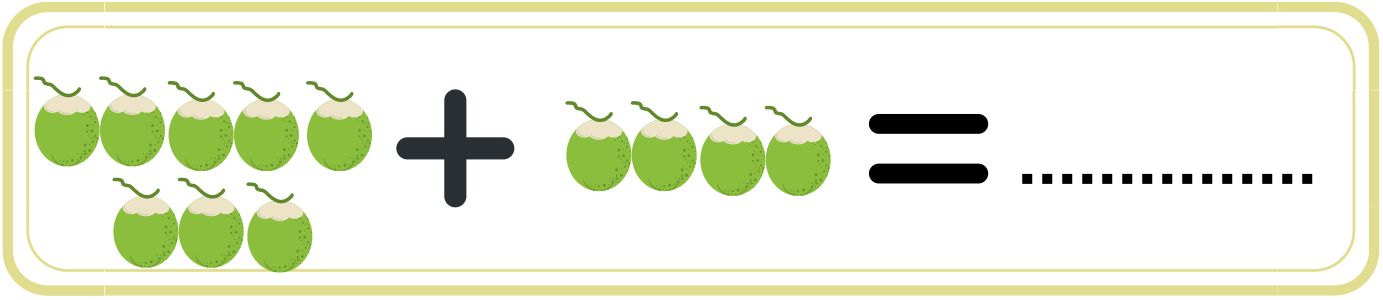

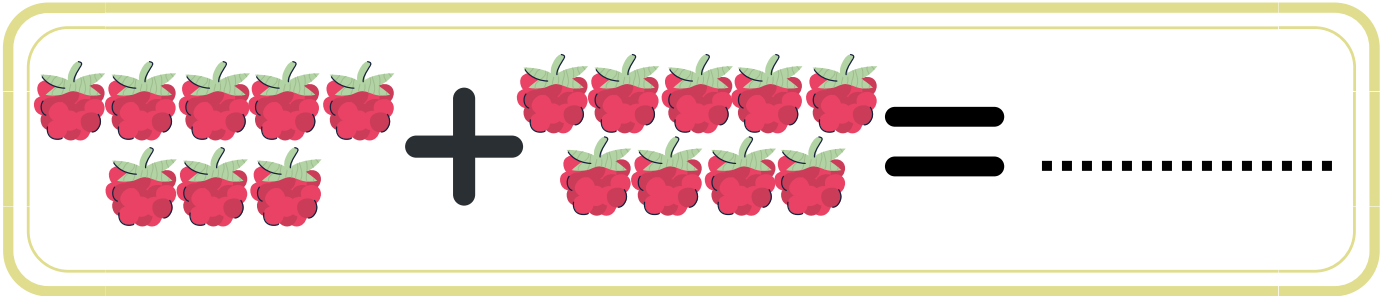

Nom:_____ Date:_____