NOM:

Compte les animaux et écris la réponse.

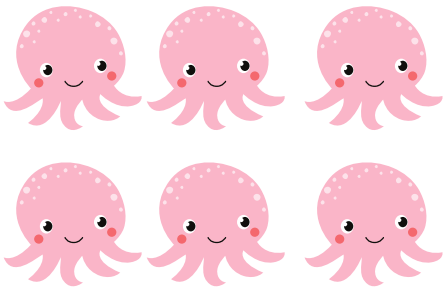

+

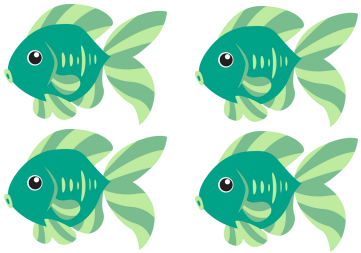

= ☐

☐ ☐

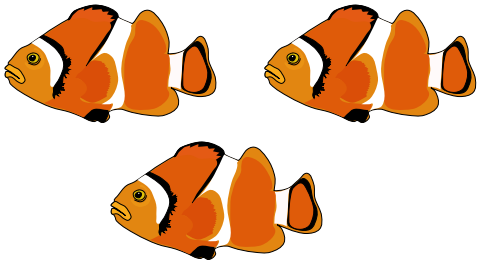

+

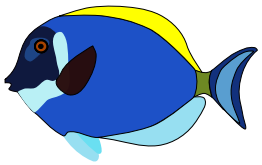

= ☐

☐ ☐

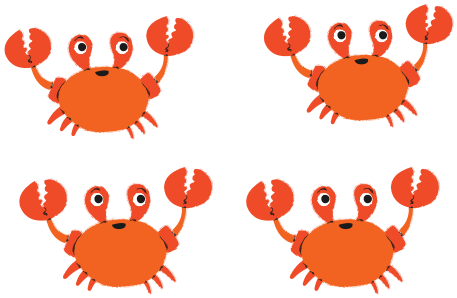

+

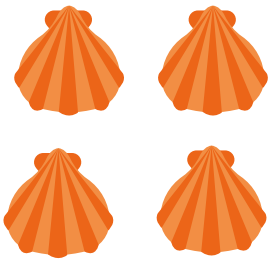

= ☐

☐ ☐